Goldilocks and the Three Bears Addition to 20

Write the answers in the circles. Then, write the number sentence on the line below.

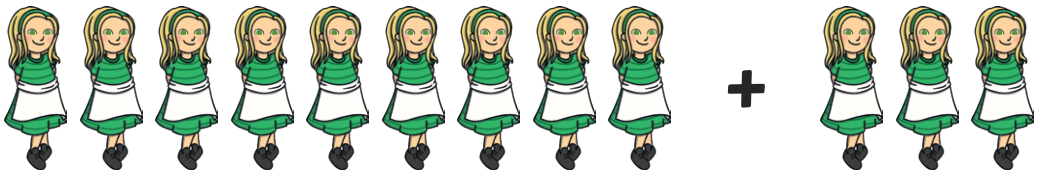

_____

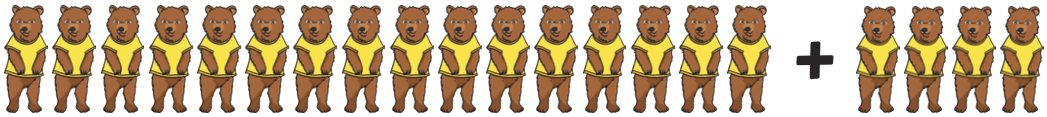

_____

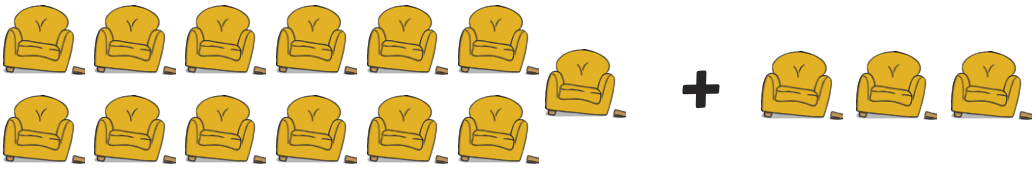

_____

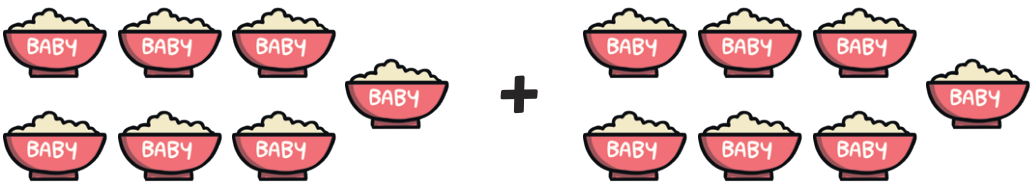

_____

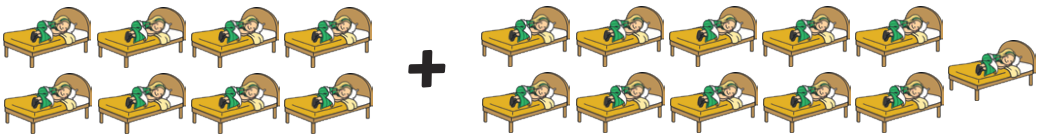

_____

Goldilocks and the Three Bears
Addition to 20

Write the answers in the circles. Then, write the number sentence on the line below.

15 + 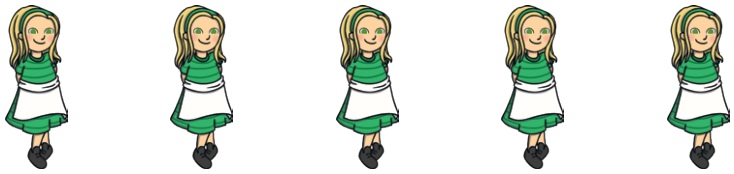 **=**

_____

9 + 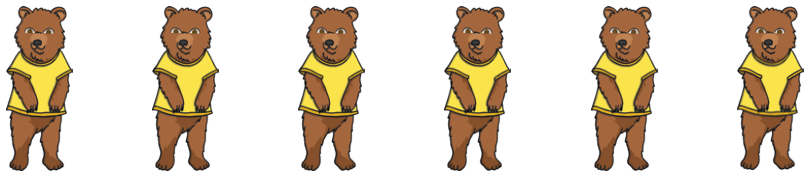 **=**

_____

11 + 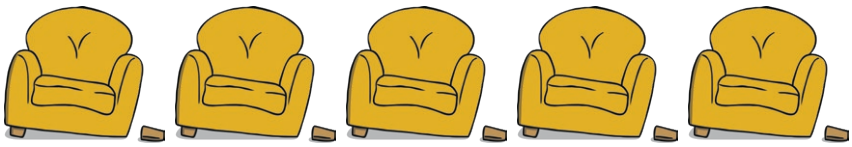 **=**

_____

7 + 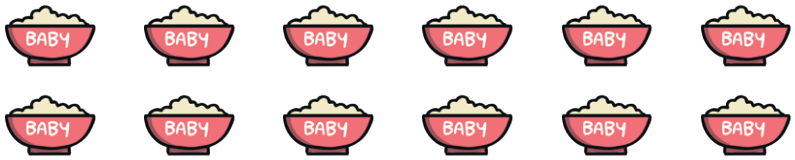

=

_____

12 + 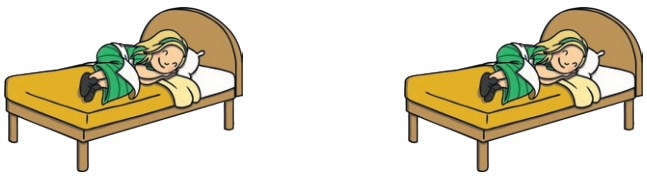 **=**

_____

Goldilocks and the Three Bears Addition to 20

Write the answers in the circles. Then, write the number sentence on the line below.

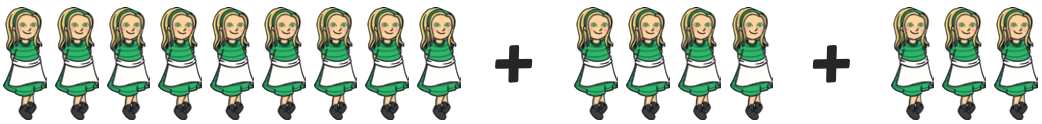 + + = ◯

_____

20 = 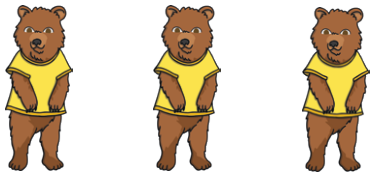 + ◯

_____

◯ + 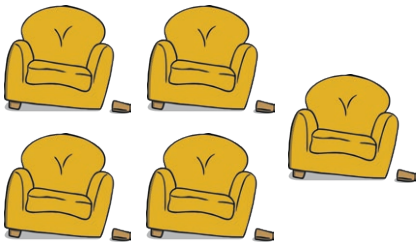 = 14

_____

17 = ◯ + 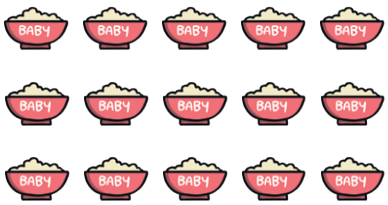

_____

14 + ◯ = 19

_____

Goldilocks and the Three Bears Addition to 20 **Answers**

Write the answers in the circles. Then, write the number sentence on the line below.

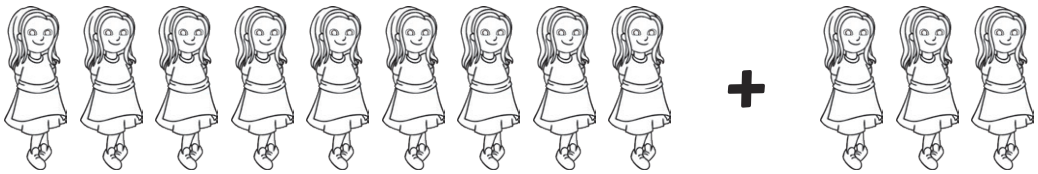

12

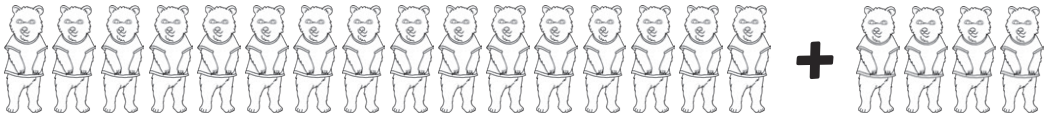

20

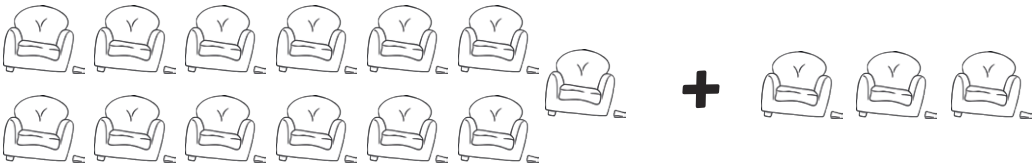

16

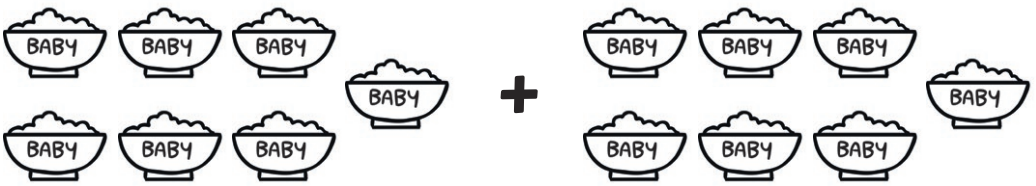

14

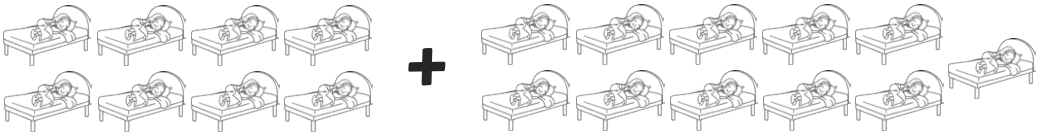

19

Goldilocks and the Three Bears Addition to 20 **Answers**

Write the answers in the circles. Then, write the number sentence on the line below.

15 + 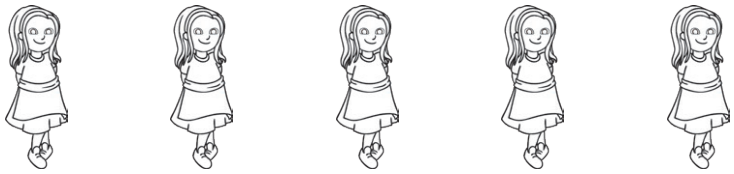 **=** **20**

9 + 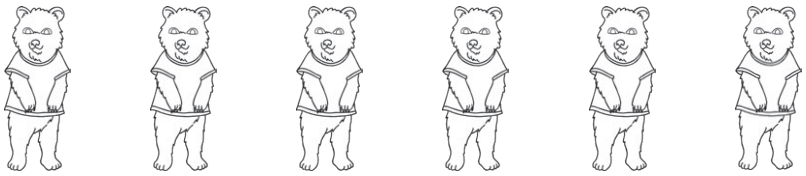 **=** **15**

11 + 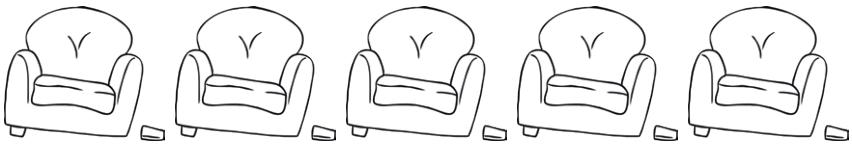 **=** **16**

7 + 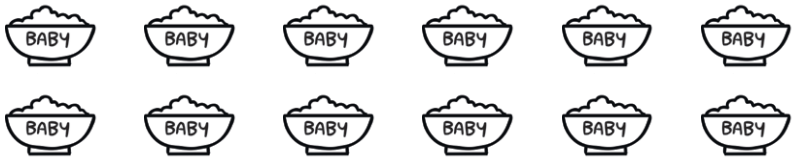 **=** **19**

12 + 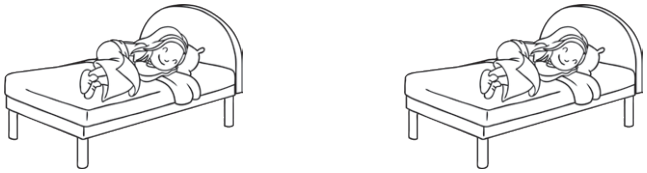 **=** **14**

Goldilocks and the Three Bears Addition to 20 **Answers**

Write the answers in the circles. Then, write the number sentence on the line below.

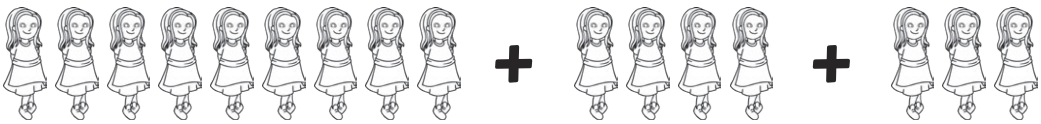

+ + = **16**

20 = 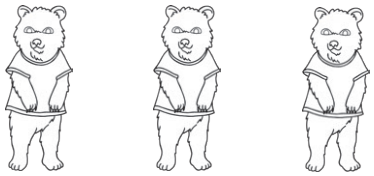 + **17**

9 + 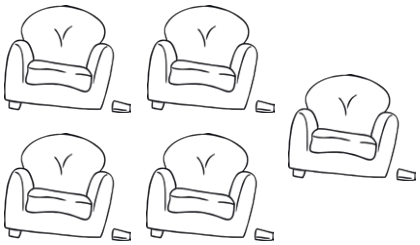 = **14**

17 = **2** + 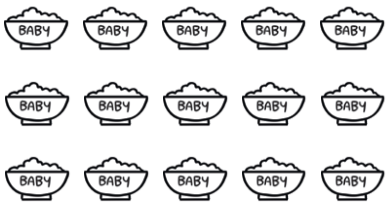

14 + **5** = **19**